HOW MANY SIDES?

Count the number of sides of each shape and colour the correct number.

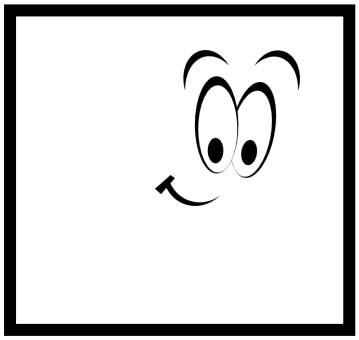

2 3 4

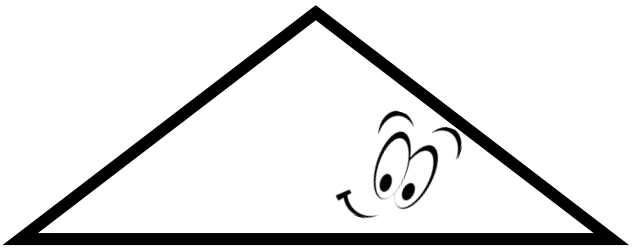

3 4 5

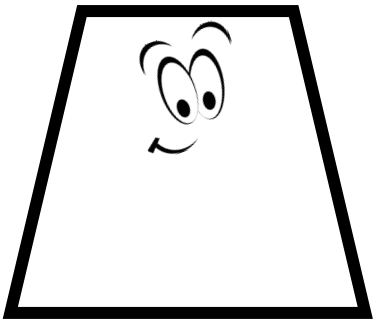

3 4 5

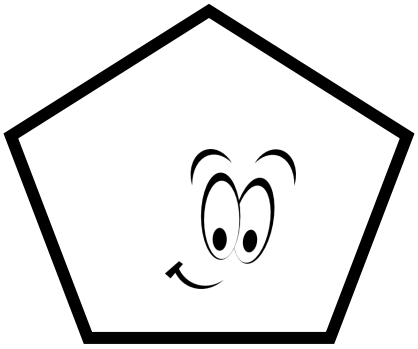

4 5 6

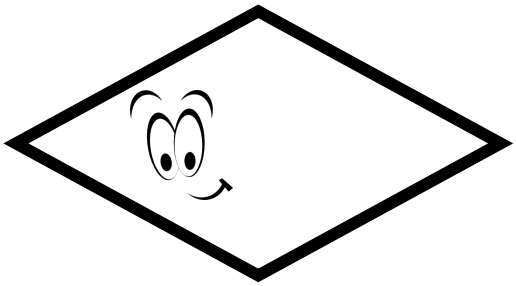

4 5 6

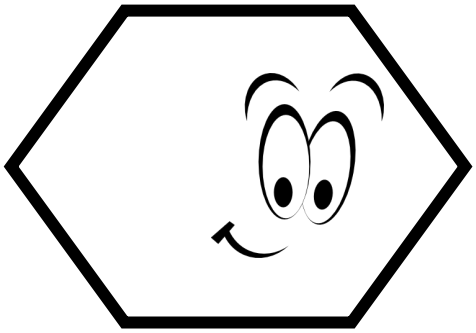

5 6 7

©Lizard Learning Pty Ltd